# Number Facts to 20
## Fatti sui numeri fino a 20

**I can make pairs of numbers that add to make 0, 1, 2 and 3.**
Riesco a sommare una coppia di numeri che insieme fanno 0, 1, 2 e 3.

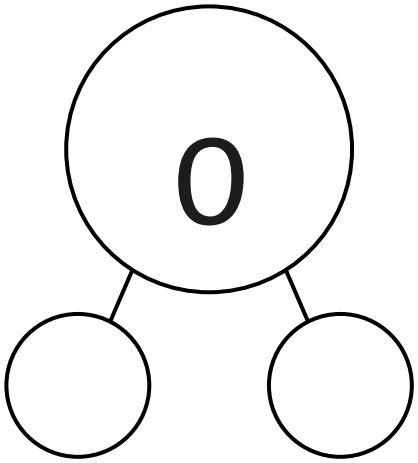

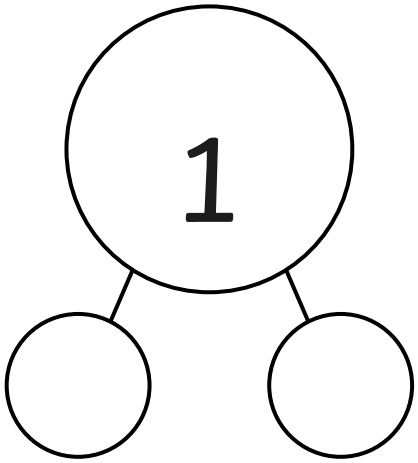

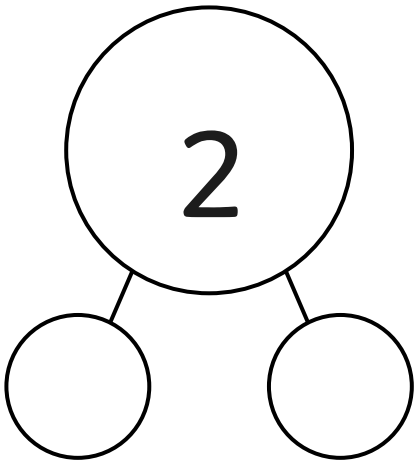

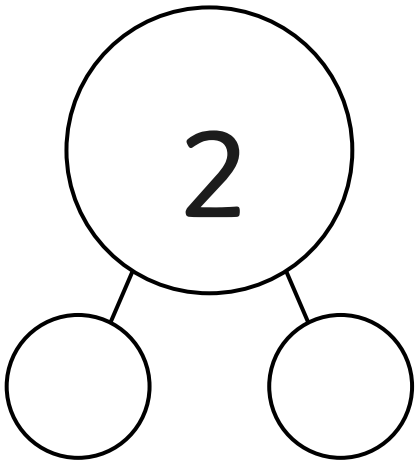

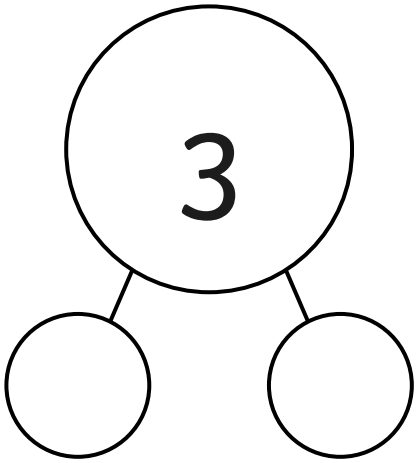

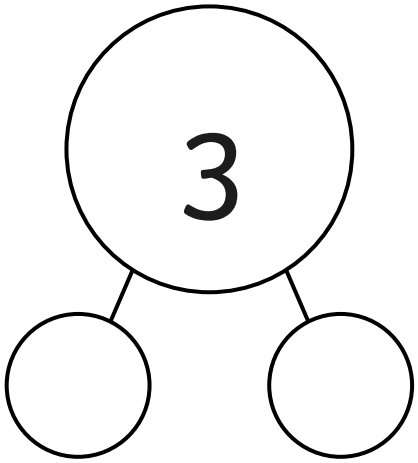

**Write all of the different pairs of numbers that add up to make the number in the larger shape.**
Scrivi le diverse coppie di numeri che se sommate danno il numero nella figura più grande.

visit twinkl.com

# Number Facts to 20
## Fatti sui numeri fino a 20

**I can make pairs of numbers that add to make 4 and 5.**
Riesco a sommare una coppia di numeri che insieme fanno 4 e 5.

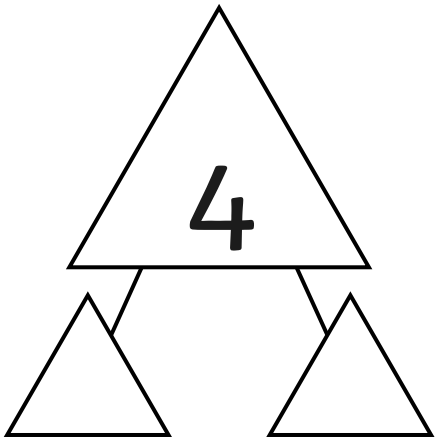

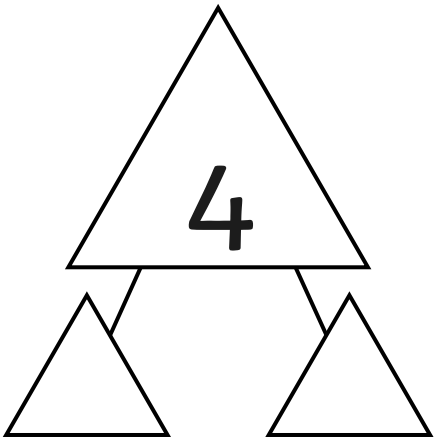

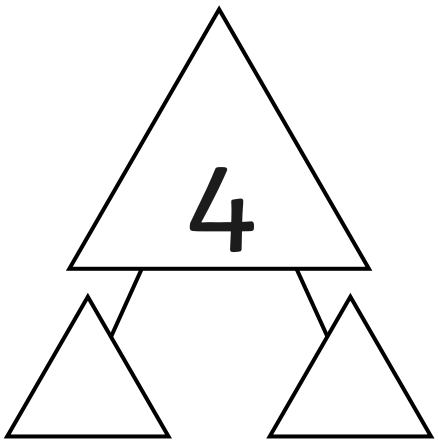

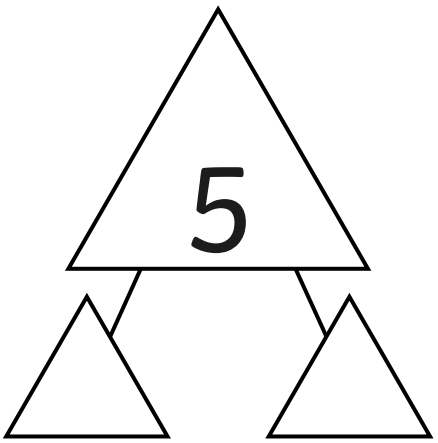

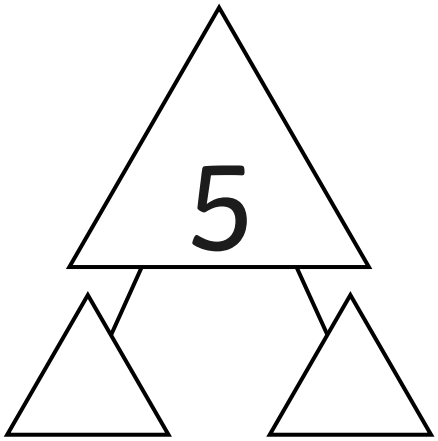

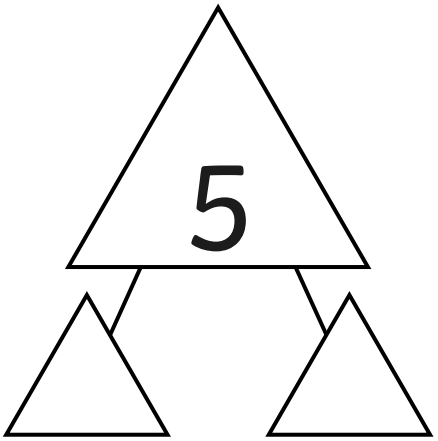

**Write all of the different pairs of numbers that add up to make the number in the larger shape.**
Scrivi le diverse coppie di numeri che se sommate danno il numero nella figura più grande.

visit twinkl.com

# Number Facts to 20
## Fatti sui numeri fino a 20

**I can make pairs of numbers that add to make 6 and 7.**
Riesco a sommare una coppia di numeri che insieme fanno 6 e 7.

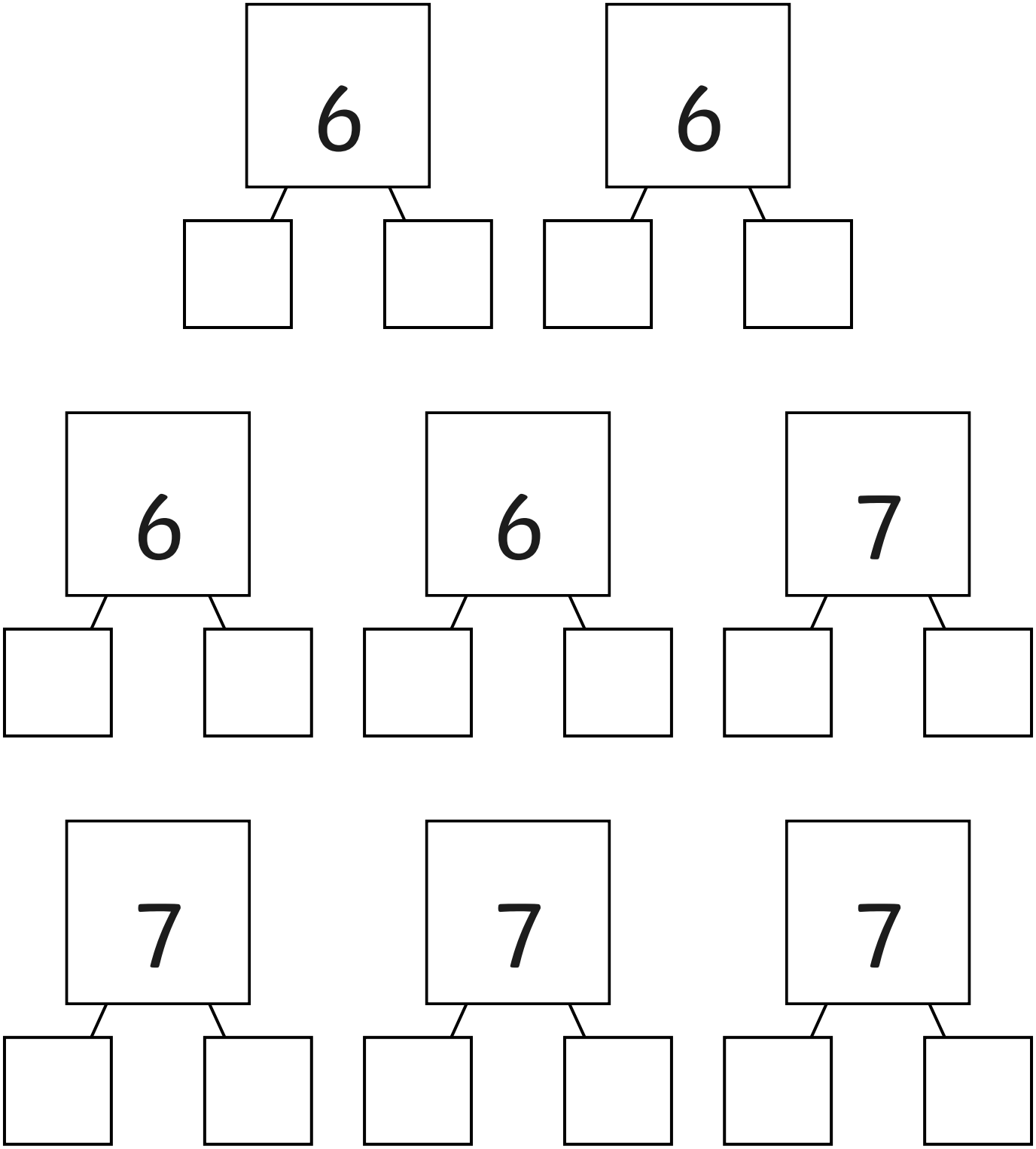

**Write all of the different pairs of numbers that add up to make the number in the larger shape.**
Scrivi le diverse coppie di numeri che se sommate danno il numero nella figura più grande.

visit twinkl.com

# Number Facts to 20
## Fatti sui numeri fino a 20

**I can make pairs of numbers that add to make 8 and 9.**
Riesco a sommare una coppia di numeri che insieme fanno 8 e 9.

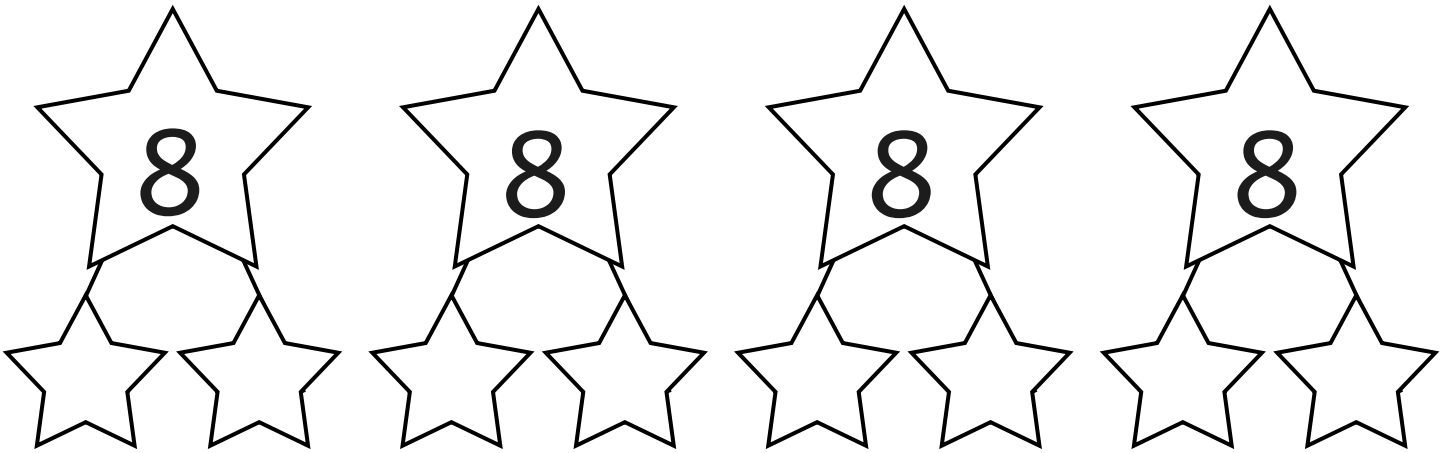

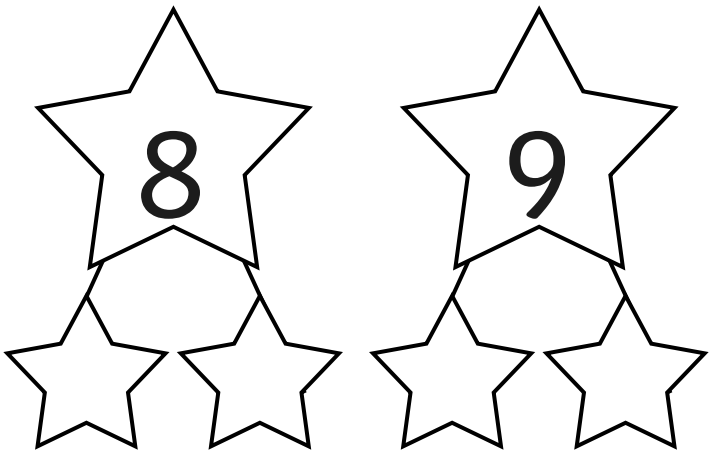

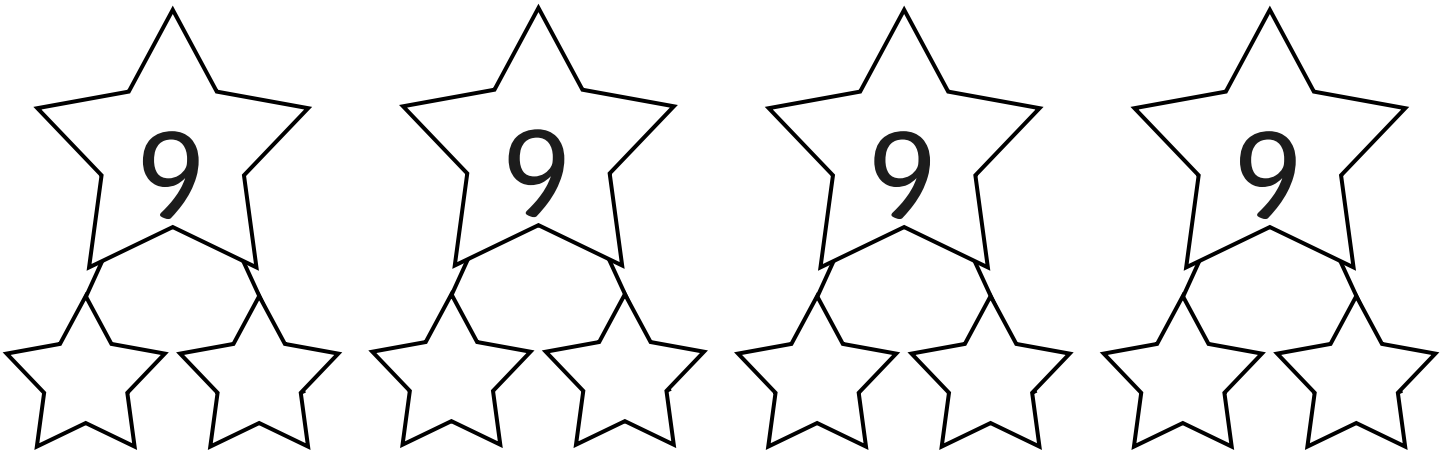

**Write all of the different pairs of numbers that add up to make the number in the larger shape.**
Scrivi le diverse coppie di numeri che se sommate danno il numero nella figura più grande.

visit twinkl.com

# Number Facts to 20
## Fatti sui numeri fino a 20

**I can make pairs of numbers that add to make 10.**
Riesco a sommare una coppia di numeri che insieme fanno 10.

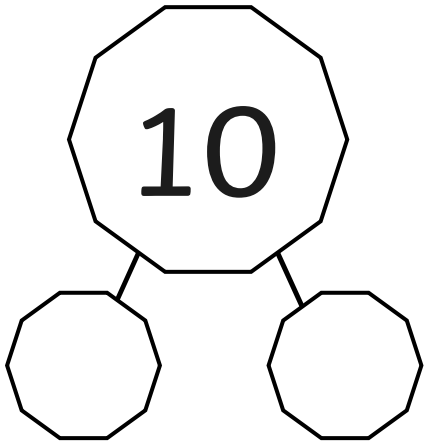

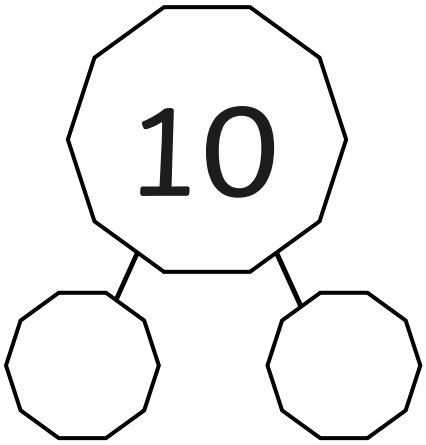

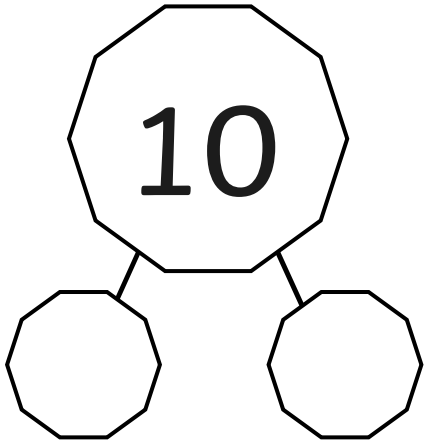

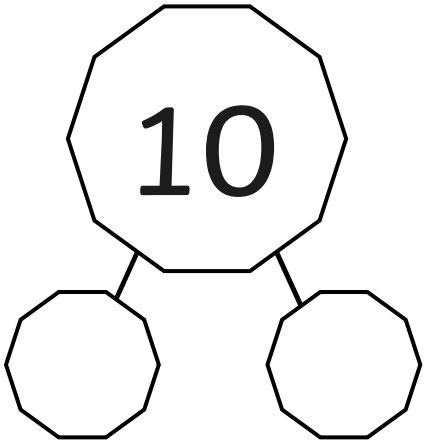

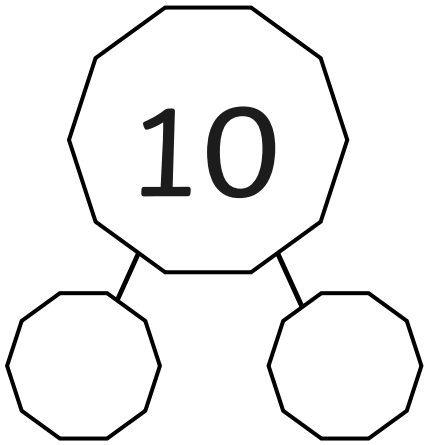

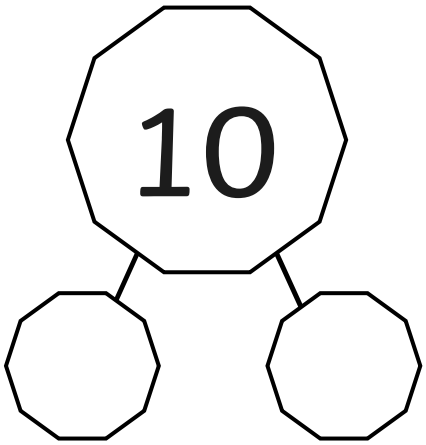

**Write all of the different pairs of numbers that add up to make the number in the larger shape.**
Scrivi le diverse coppie di numeri che se sommate danno il numero nella figura più grande.

visit twinkl.com

# Number Facts to 20
## Fatti sui numeri fino a 20

**I can make pairs of numbers that add to make 11.**
Riesco a sommare una coppia di numeri che insieme fanno 11.

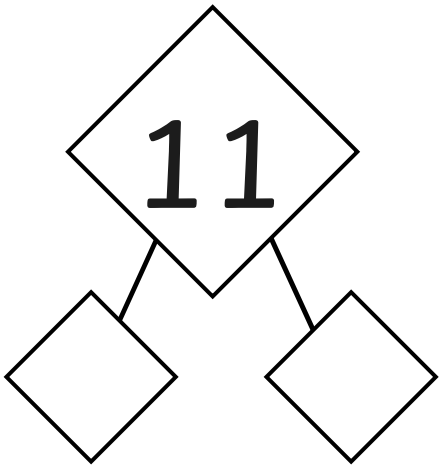

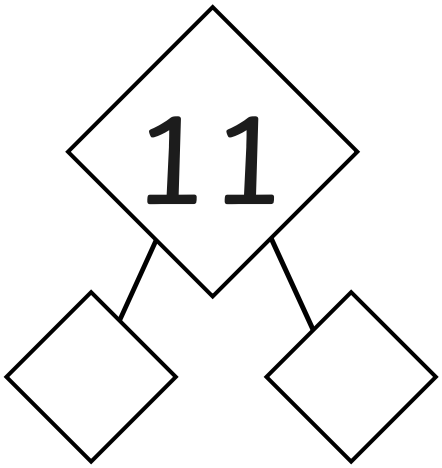

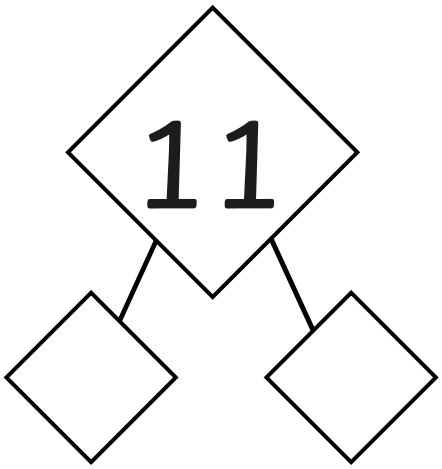

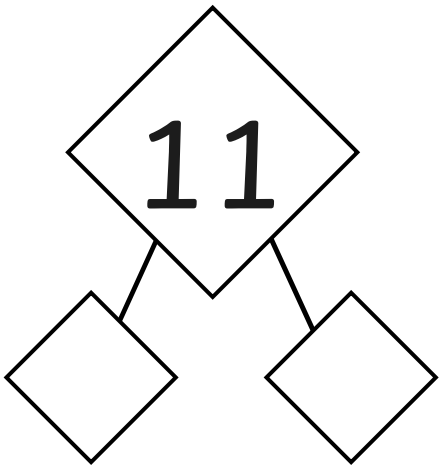

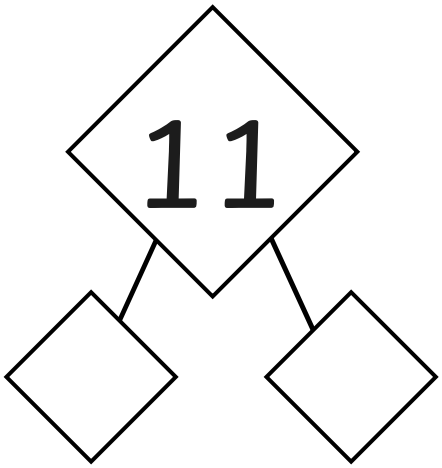

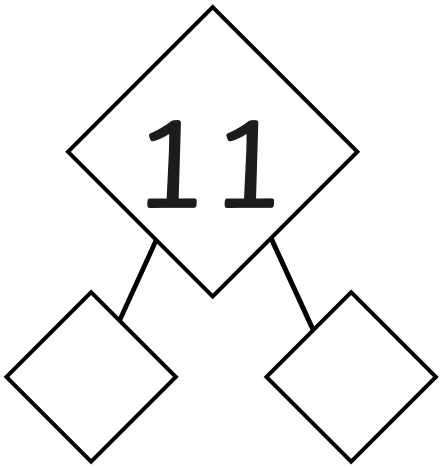

**Write all of the different pairs of numbers that add up to make the number in the larger shape.**
Scrivi le diverse coppie di numeri che se sommate danno il numero nella figura più grande.

visit twinkl.com

# Number Facts to 20
## Fatti sui numeri fino a 20

**I can make pairs of numbers that add to make 12.**
Riesco a sommare una coppia di numeri che insieme fanno 12.

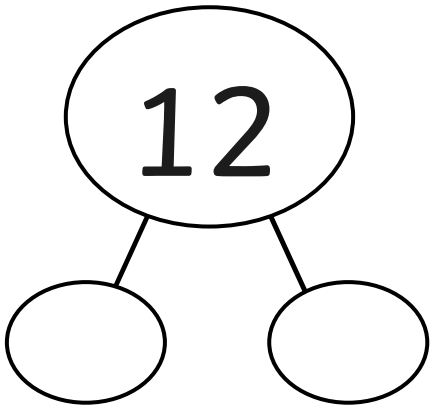

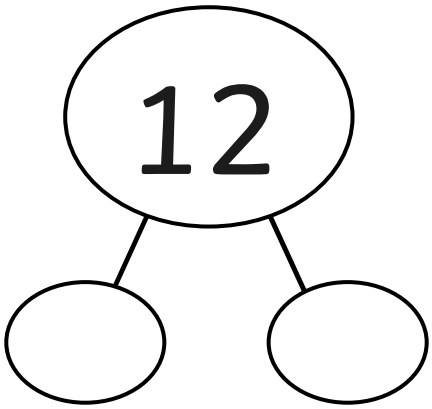

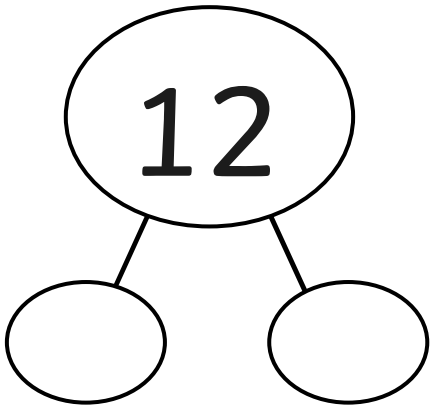

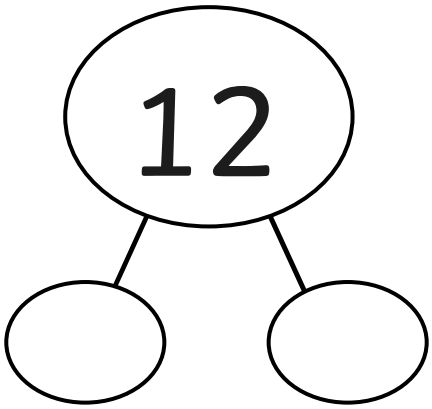

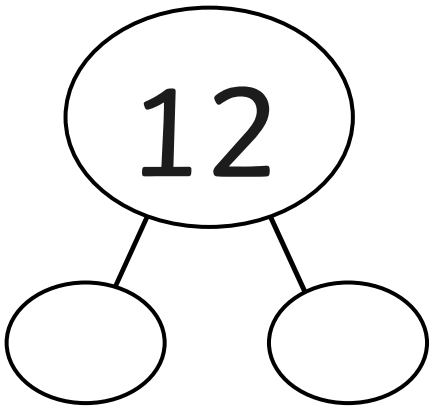

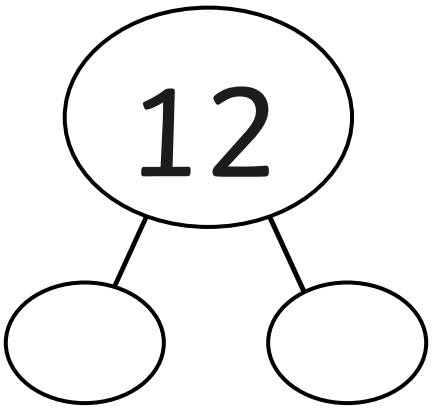

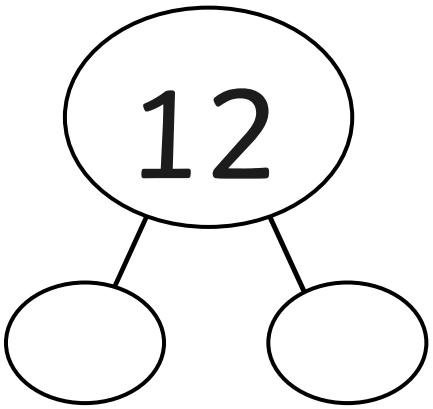

**Write all of the different pairs of numbers that add up to make the number in the larger shape.**
Scrivi le diverse coppie di numeri che se sommate danno il numero nella figura più grande.

visit twinkl.com

# Number Facts to 20
## Fatti sui numeri fino a 20

**I can make pairs of numbers that add to make 13.**
Riesco a sommare una coppia di numeri che insieme fanno 13.

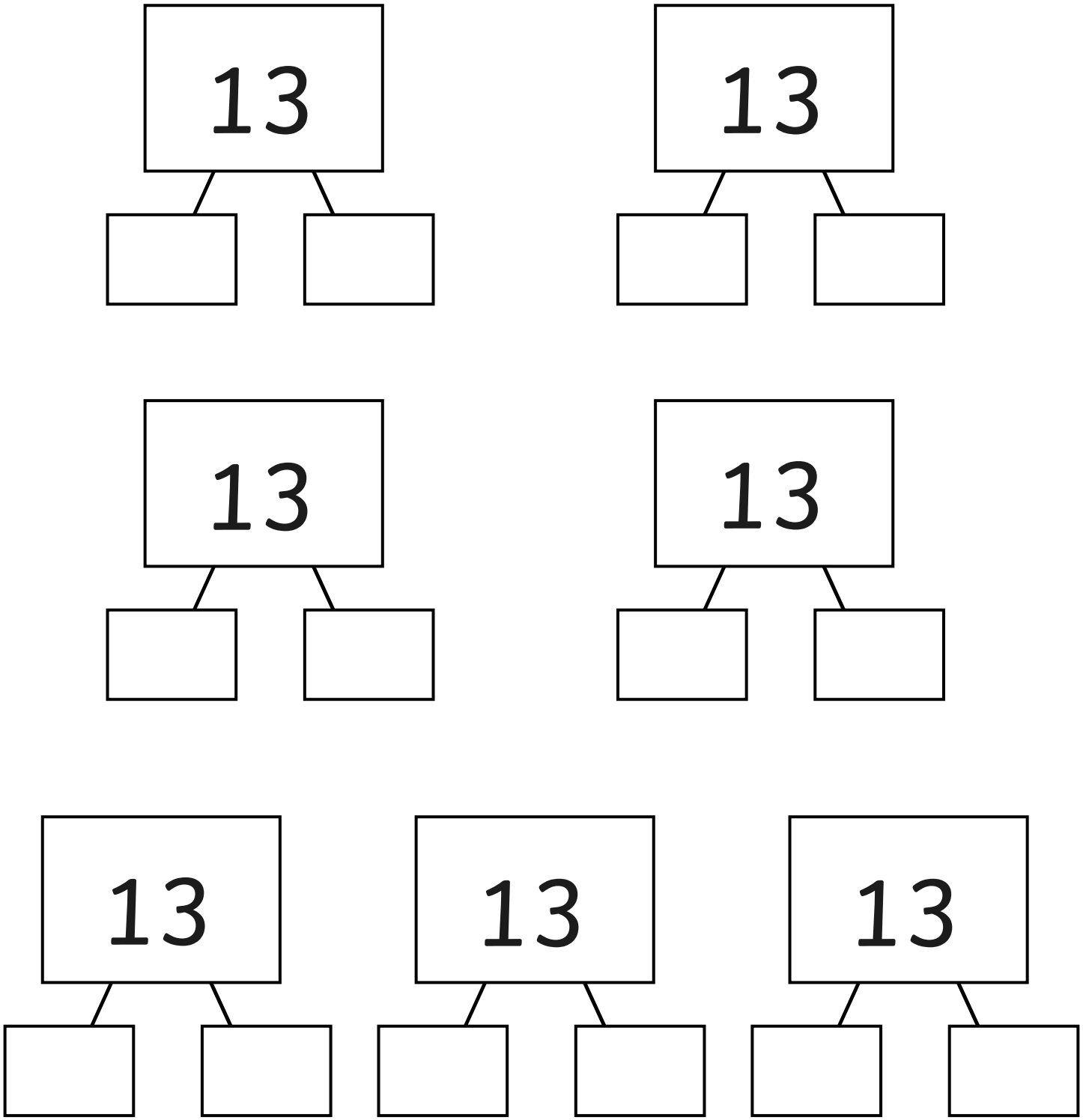

**Write all of the different pairs of numbers that add up to make the number in the larger shape.**
Scrivi le diverse coppie di numeri che se sommate danno il numero nella figura più grande.

visit twinkl.com

# Number Facts to 20
## Fatti sui numeri fino a 20

**I can make pairs of numbers that add to make 14.**
Riesco a sommare una coppia di numeri che insieme fanno 14.

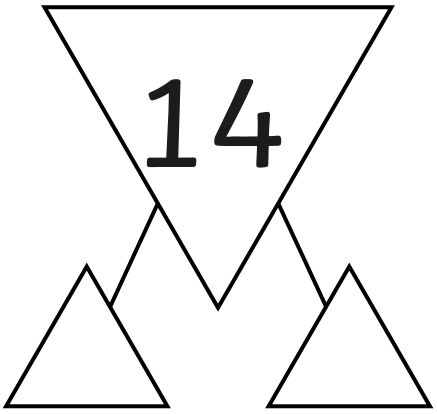

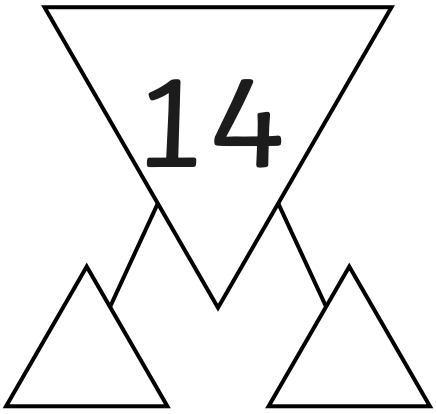

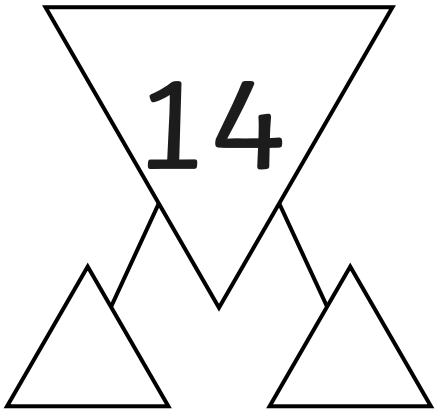

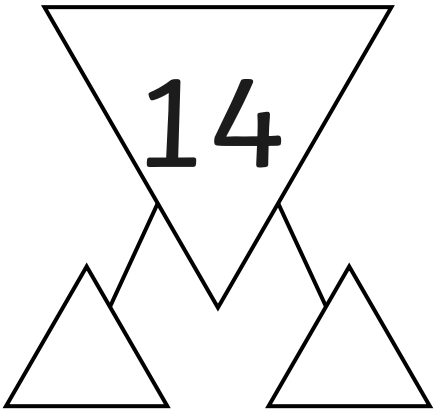

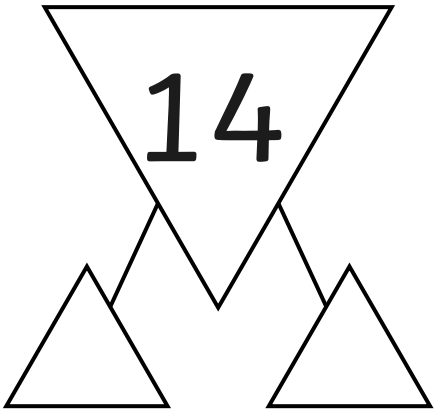

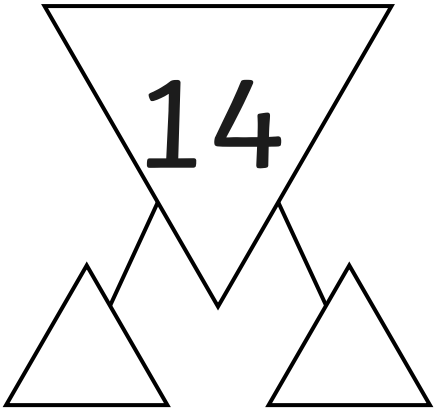

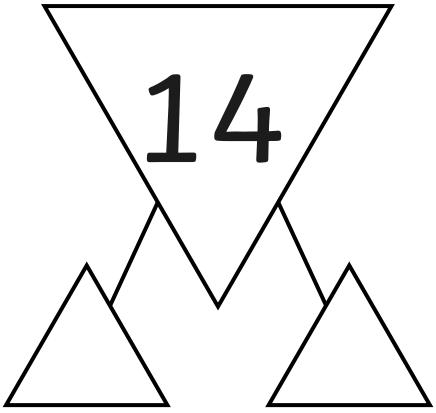

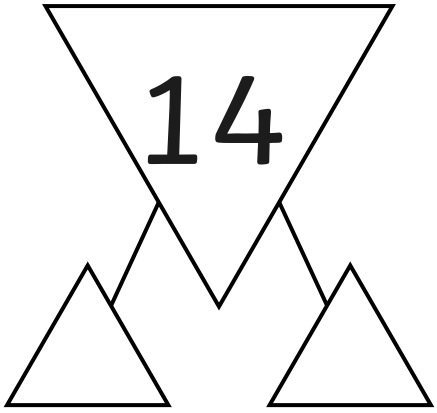

**Write all of the different pairs of numbers that add up to make the number in the larger shape.**
Scrivi le diverse coppie di numeri che se sommate danno il numero nella figura più grande.

visit twinkl.com

# Number Facts to 20
## Fatti sui numeri fino a 20

**I can make pairs of numbers that add to make 15.**
Riesco a sommare una coppia di numeri che insieme fanno 15.

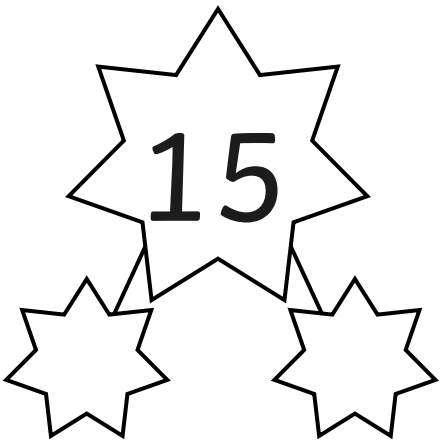

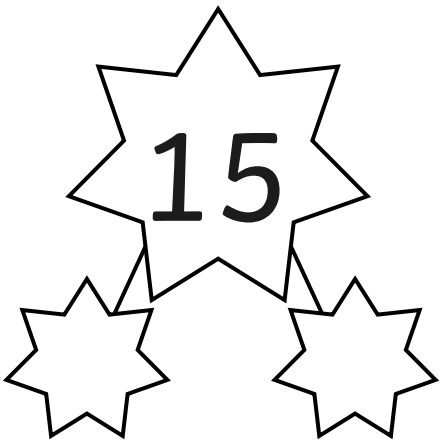

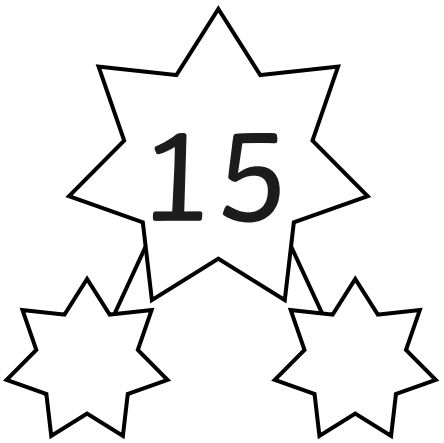

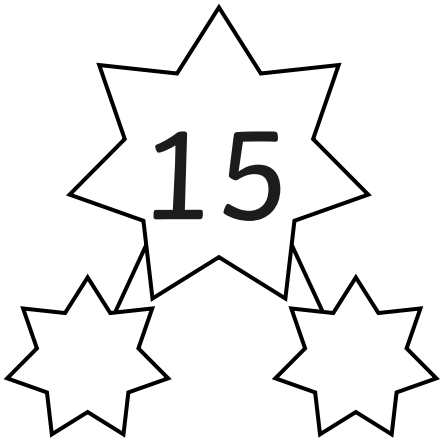

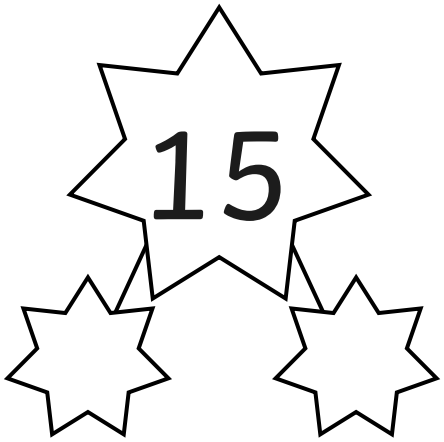

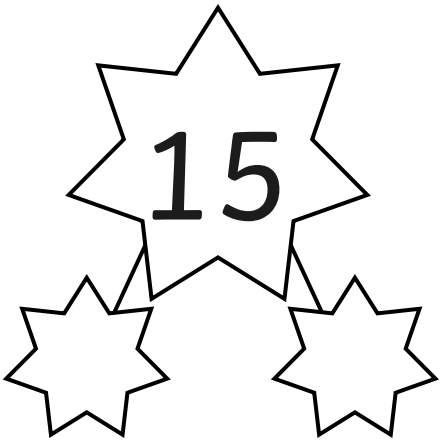

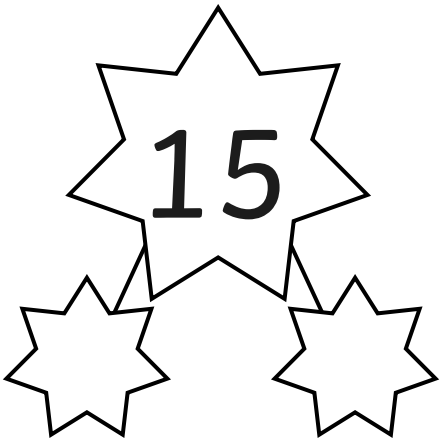

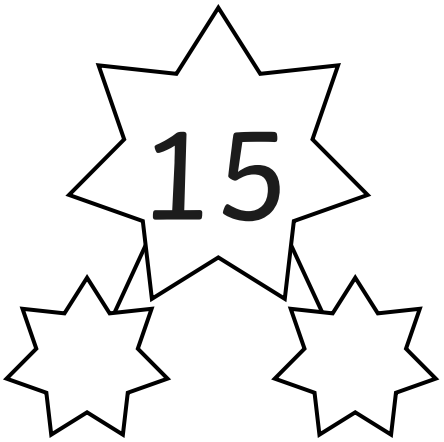

**Write all of the different pairs of numbers that add up to make the number in the larger shape.**
Scrivi le diverse coppie di numeri che se sommate danno il numero nella figura più grande.

visit twinkl.com

# Number Facts to 20
## Fatti sui numeri fino a 20

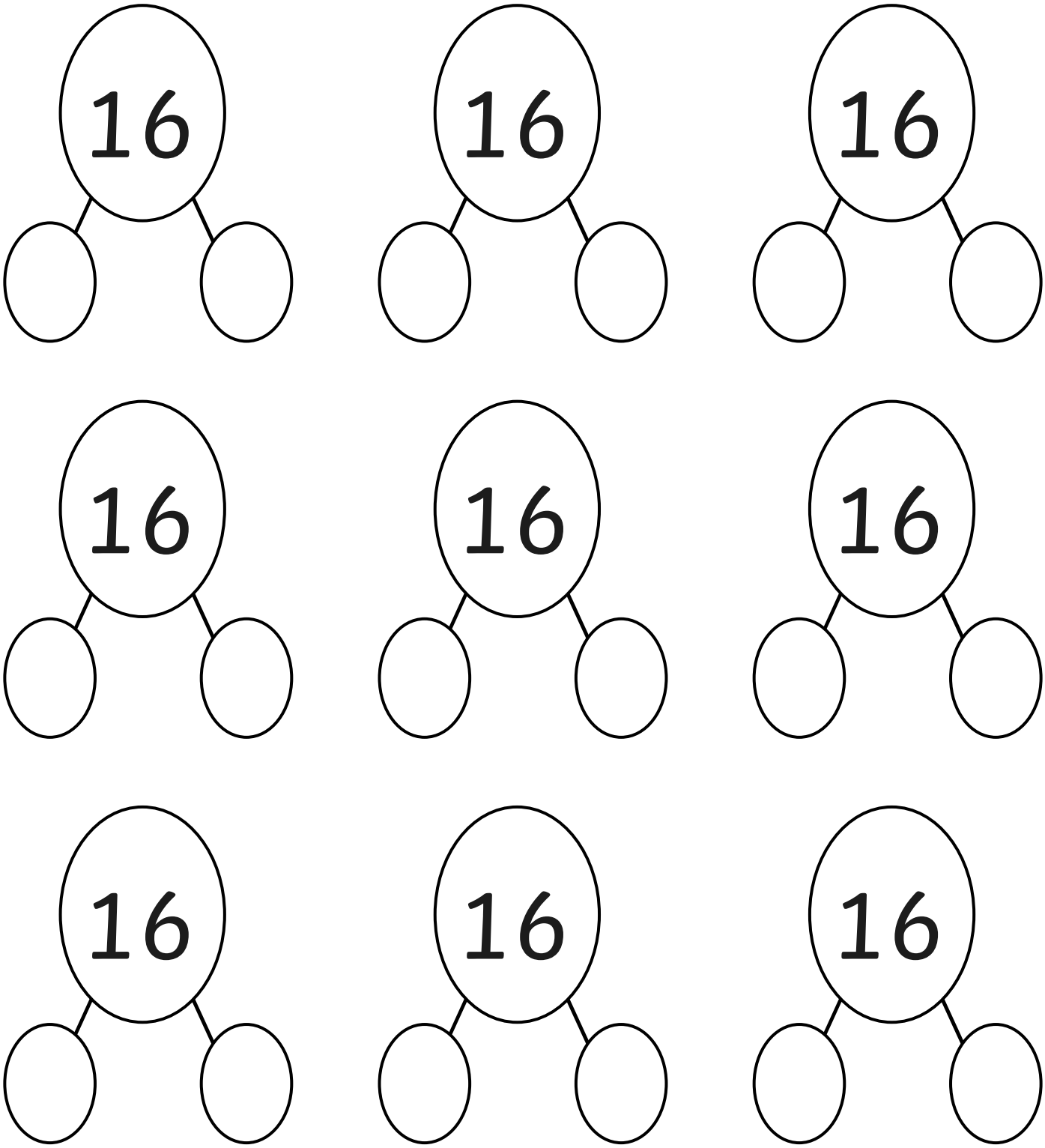

**I can make pairs of numbers that add to make 16.**
Riesco a sommare una coppia di numeri che insieme fanno 16.

**Write all of the different pairs of numbers that add up to make the number in the larger shape.**
Scrivi le diverse coppie di numeri che se sommate danno il numero nella figura più grande.

visit twinkl.com

# Number Facts to 20
## Fatti sui numeri fino a 20

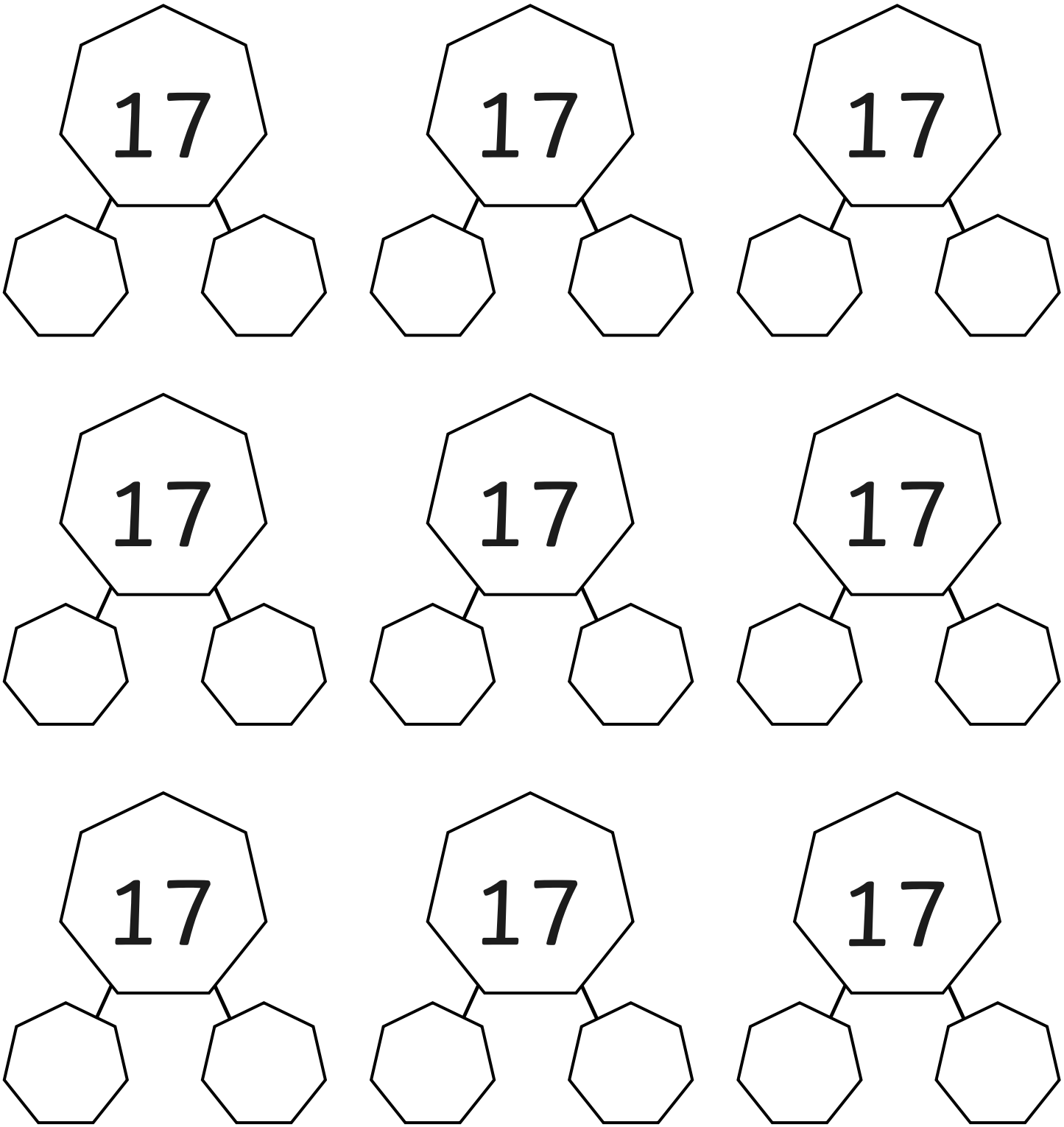

**I can make pairs of numbers that add to make 17.**
Riesco a sommare una coppia di numeri che insieme fanno 17.

**Write all of the different pairs of numbers that add up to make the number in the larger shape.**
Scrivi le diverse coppie di numeri che se sommate danno il numero nella figura più grande.

visit twinkl.com

# Number Facts to 20
## Fatti sui numeri fino a 20

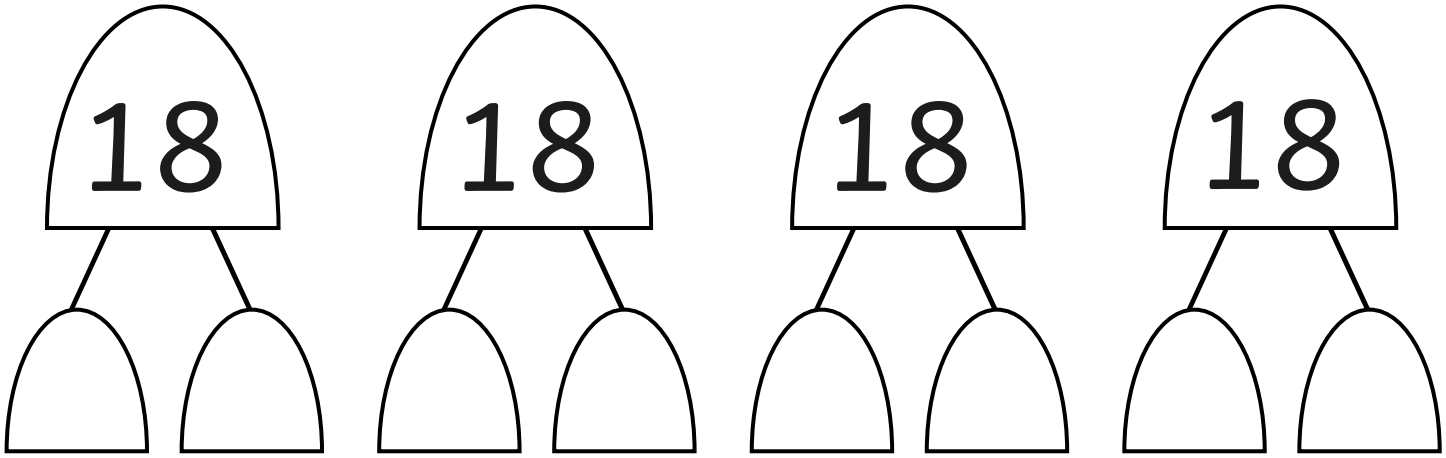

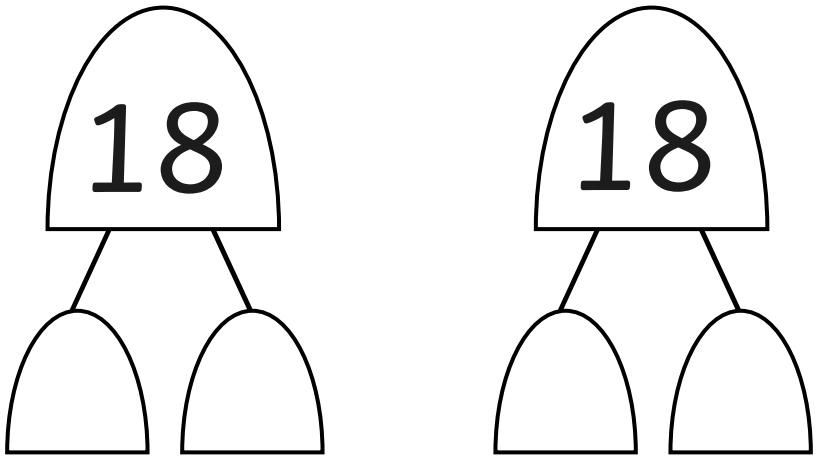

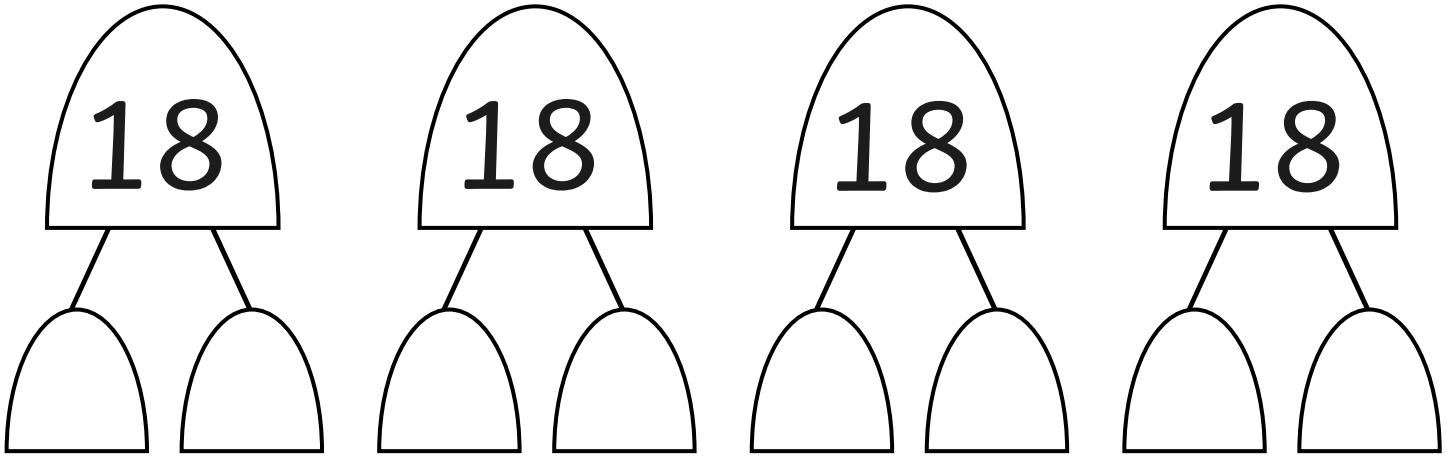

**I can make pairs of numbers that add to make 18.**
Riesco a sommare una coppia di numeri che insieme fanno 18.

**Write all of the different pairs of numbers that add up to make the number in the larger shape.**
Scrivi le diverse coppie di numeri che se sommate danno il numero nella figura più grande.

visit twinkl.com

# Number Facts to 20
## Fatti sui numeri fino a 20

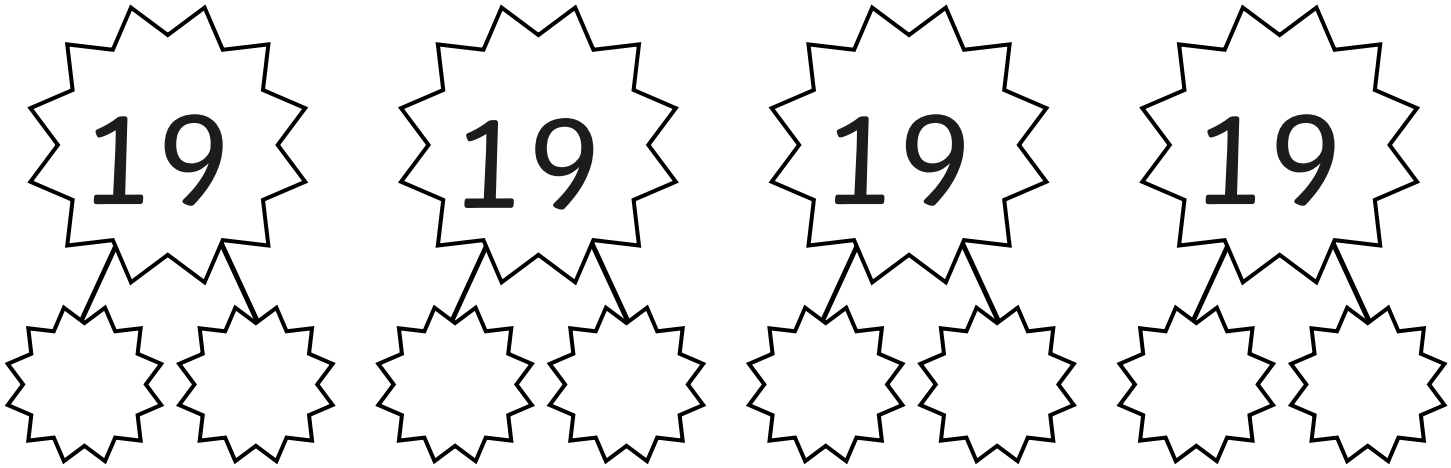

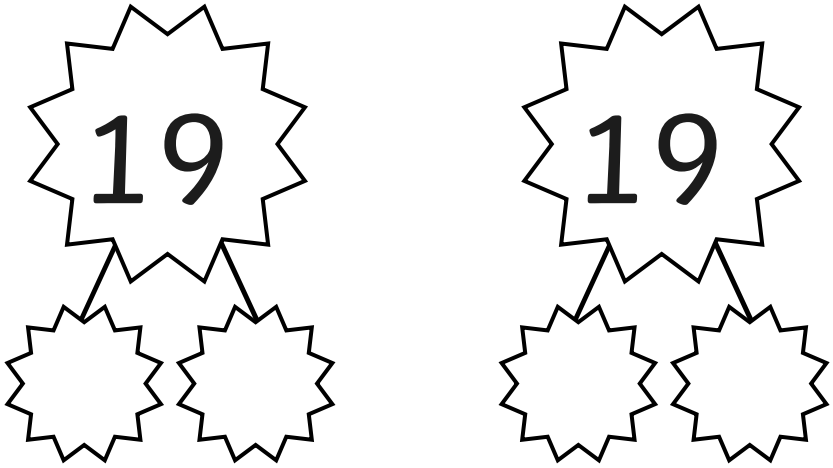

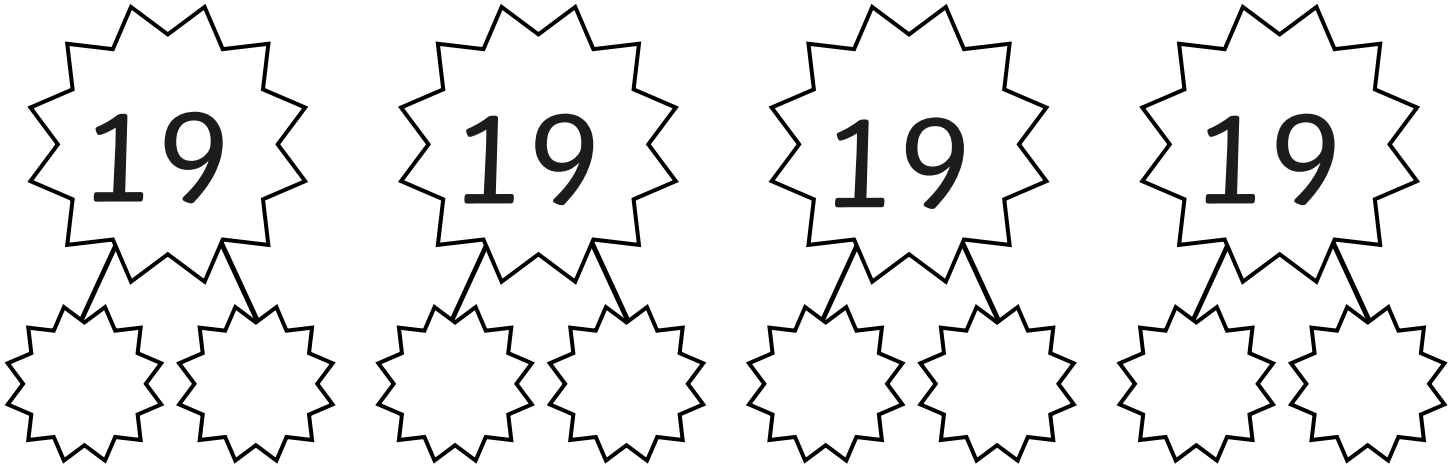

**I can make pairs of numbers that add to make 19.**
Riesco a sommare una coppia di numeri che insieme fanno 19.

**Write all of the different pairs of numbers that add up to make the number in the larger shape.**
Scrivi le diverse coppie di numeri che se sommate danno il numero nella figura più grande.

visit twinkl.com

# Number Facts to 20
## Fatti sui numeri fino a 20

**I can make pairs of numbers that add to make 20.**
Riesco a sommare una coppia di numeri che insieme fanno 20.

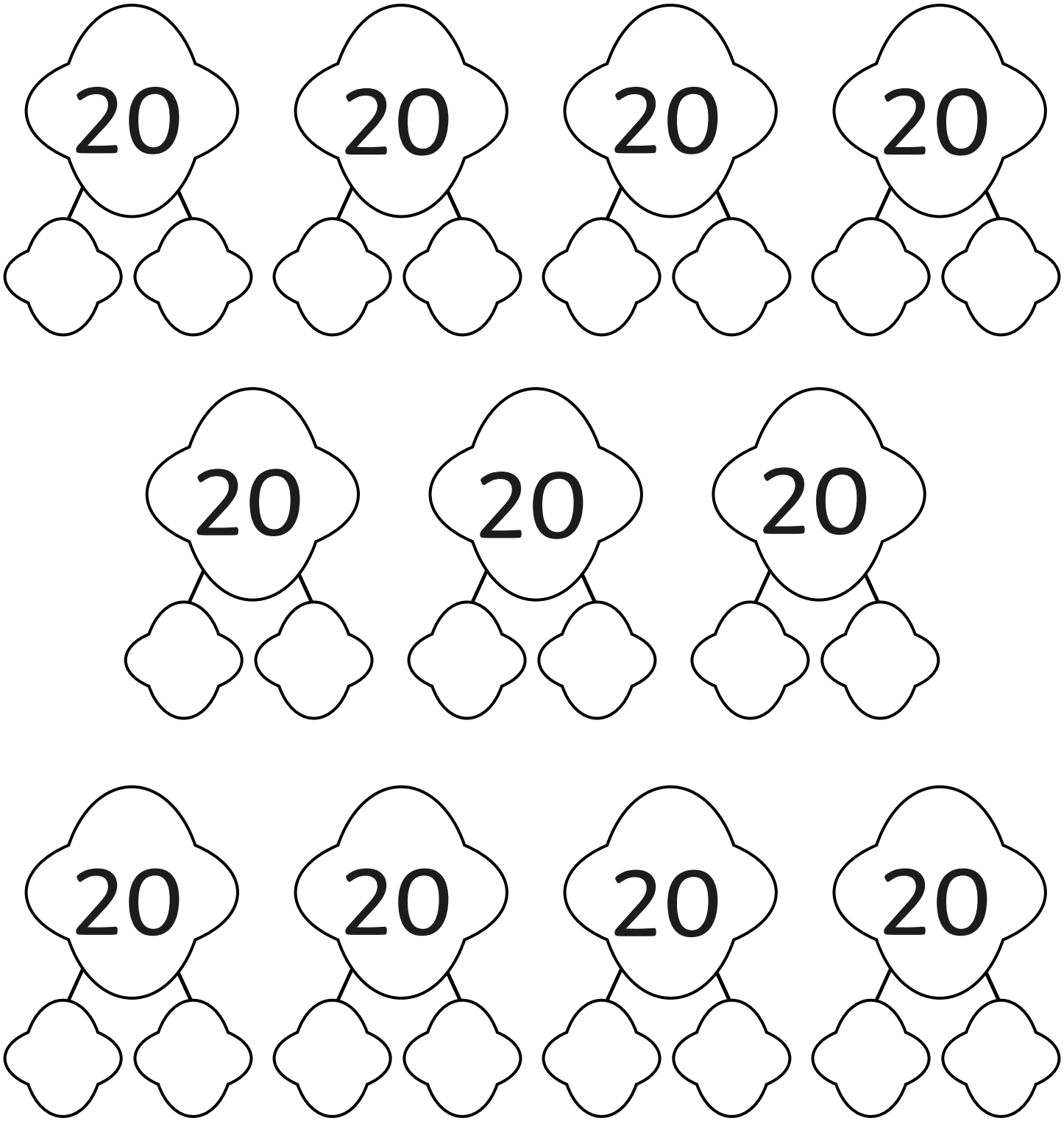

**Write all of the different pairs of numbers that add up to make the number in the larger shape.**
Scrivi le diverse coppie di numeri che se sommate danno il numero nella figura più grande.

visit twinkl.com