TARGET To complete a symmetric figure with respect to a line of symmetry.

Examples

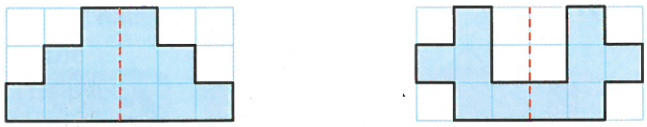

A

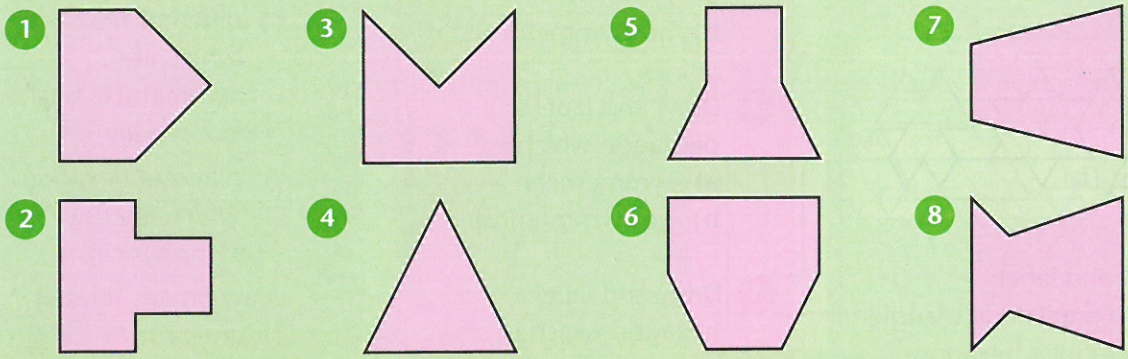

Copy the shapes. Draw on one line of symmetry.

B

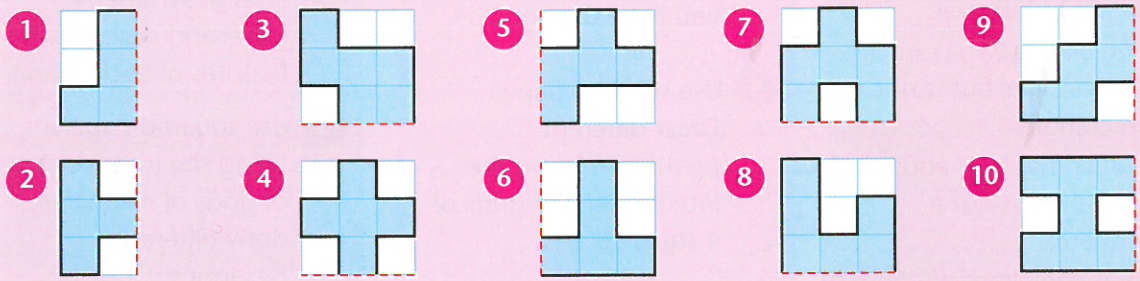

Used squared paper. Copy the shape and the mirror line and draw the reflection.

C

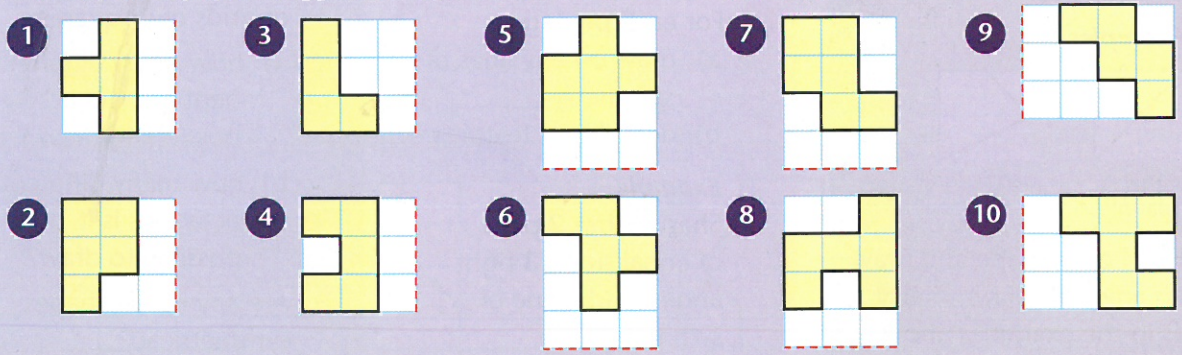

Used squared paper. Copy the shape and the mirror line and draw the reflection.