Unit 7: Lesson 3 **Name_____**

Guided Learning Task 1 (use the bars if you need to)

1. Find $\frac{1}{4}$ of 8 _____

2. Find $\frac{1}{4}$ of 24 _____

3. Find $\frac{1}{4}$ of 16 _____

4. Find $\frac{1}{4}$ of 28 _____

Guided Learning Task 2 (use equipment or diagrams to help you)

1. A shop has 12 apples. It sells $\frac{1}{4}$ of the apples.

   How many apples did the shop sell? _____

2. Tom has 20 toy cars. He gives $\frac{1}{4}$ of them to Ali.

   How many toy cars does Ali get? _____

3. In the playground there are 16 children. $\frac{1}{4}$ of them are boys.

   How many boys are there? _____

4. Write the number which is a quarter of 32. _____

5. Ben has one quarter the number of stickers that Kim has.

   Kim has 20 stickers. How many does Ben have? _____

6. I'm thinking of a number. It is one quarter of 32.

   What is my number?

© Red Rose Mastery Maths Scheme: Year 2 (2020)

Independent Learning

1. Find $\frac{1}{4}$ of 12 _____

2. Find $\frac{1}{4}$ of 24 _____

3. Find $\frac{1}{4}$ of 8 _____

4. Find $\frac{1}{4}$ of 16 _____

5. Find $\frac{1}{4}$ of 28 _____

6. $\frac{1}{4}$ of 20 = _____

7. $\frac{1}{4}$ of ____ = 2

8. $\frac{1}{4}$ of ____ = 4

9. $\frac{1}{4}$ of ____ = 5

10. $\frac{1}{4}$ of ____ = 3

Match:

$\frac{1}{4}$ of 20 ●

$\frac{1}{4}$ of 16 ●

$\frac{1}{4}$ of 8 ●

$\frac{1}{4}$ of 24 ●

$\frac{1}{4}$ of 12 ●

● 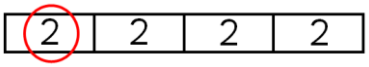

● 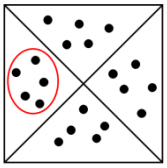

● 3

● 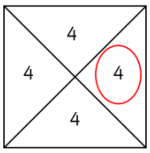

● 5

© Red Rose Mastery Maths Scheme: Year 2 (2020)

© Red Rose Mastery Maths Scheme: Year 2 (2020)