Monday 4th May 2020

Rounding remainders

1.

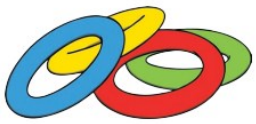

A teacher asks some children to organise a box of 37 quoits by hanging them in threes on some hooks. How many hooks are needed? Use the space below each question to record any working out.

Answer

2.

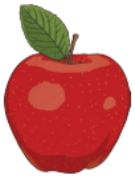

Forty-six pieces of apple are shared equally among 9 children. How many pieces of apple do each receive?

Answer

3.

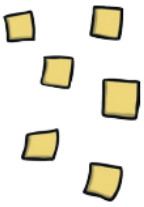

In an office, there are 8 desks. A pack of 35 sets of sticky notes need sharing equally among the desks. How many sets of sticky notes are on each desk?

Answer

4.

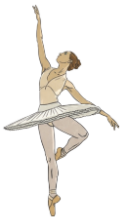

A group of 57 dancers are organised into groups of nine. How many full groups of nine can be created?

Answer

5.

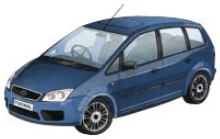

A factory makes 67 cars in one day. Each car transporter can carry 8 cars. How many transporters are needed to carry all the cars away?

Answer

6.

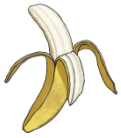

Bananas are sold in packs of five. How many complete packs of five bananas can be made from 136 bananas?

Answer

7.

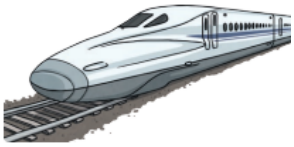

A school party of 86 children are to travel on a steam train. 9 children can fit into each compartment. How many compartments will be needed?

Answer

8.

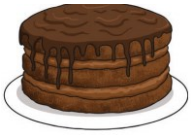

A plate holds 6 pieces of cake. How many full plates can be created from 74 pieces?

Answer